UNIVERSITY OF CAMBRIDGE INTERNATIONAL EXAMINATIONS
International General Certificate of Secondary Education

CHEMISTRY **0620/12**

Paper 1 Multiple Choice **May/June 2013**

45 Minutes

Additional Materials: Multiple Choice Answer Sheet
Soft clean eraser
Soft pencil (type B or HB is recommended)

READ THESE INSTRUCTIONS FIRST

Write in soft pencil.
Do not use staples, paper clips, highlighters, glue or correction fluid.
Write your name, Centre number and candidate number on the Answer Sheet in the spaces provided unless this has been done for you.
DO **NOT** WRITE IN ANY BARCODES.

There are **forty** questions on this paper. Answer **all** questions. For each question there are four possible answers **A**, **B**, **C** and **D**.
Choose the **one** you consider correct and record your choice in **soft pencil** on the separate Answer Sheet.

Read the instructions on the Answer Sheet very carefully.

Each correct answer will score one mark. A mark will not be deducted for a wrong answer.
Any rough working should be done in this booklet.
A copy of the Periodic Table is printed on page 16.
Electronic calculators may be used.

This document consists of **16** printed pages.

© UCLES 2013
UNIVERSITY of CAMBRIDGE International Examinations

https://xtremepape.rs/

1

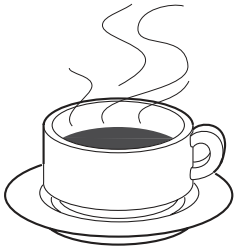

The diagram shows a cup of tea.

Which row describes the water particles in the air above the cup compared with the water particles in the cup?

	moving faster	closer together
A	✓	✓
B	✓	✗
C	✗	✓
D	✗	✗

2

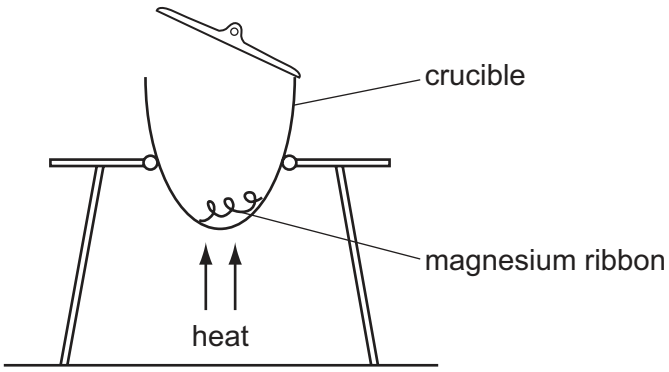

The diagram shows an experiment to find the formula of magnesium oxide.

Which piece of apparatus would be needed in addition to those shown?

A a balance

B a measuring cylinder

C a spatula

D a thermometer

https://xtremepape.rs/

3 Methanol, CH_3OH, and ethanol, C_2H_5OH, are miscible liquids.

Which diagram shows apparatus that is used to obtain methanol from a mixture of ethanol and methanol?

A

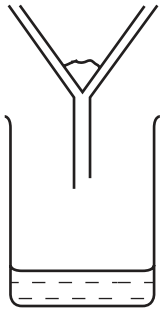

B

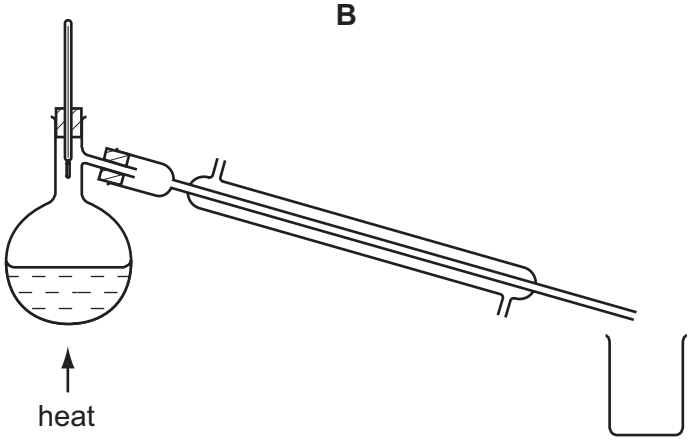

C

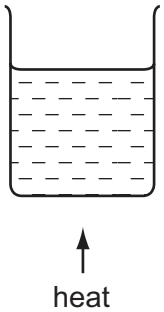

D

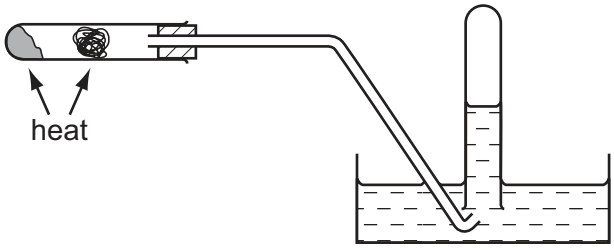

4

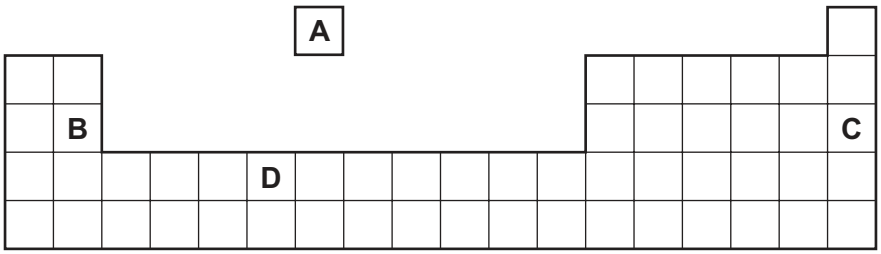

The positions of four elements are shown on the outline of the Periodic Table.

Which element forms a coloured oxide?

https://xtremepape.rs/

5

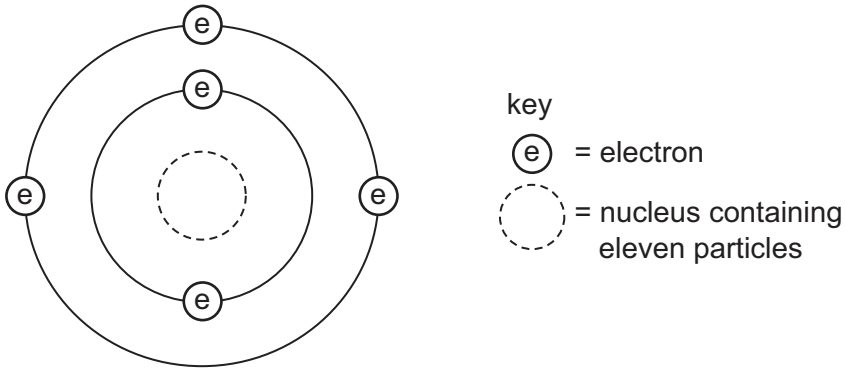

The diagram shows an atom of an element.

How many protons and neutrons are in the nucleus of the atom and in which group and period of the Periodic Table is the element found?

	number of protons	number of neutrons	group number	period number
A	5	6	3	2
B	5	11	2	3
C	6	5	3	2
D	6	11	2	3

6 Electrons from each element are shared by both of the elements in a compound.

Which compound matches this description?

A lead bromide

B sodium chloride

C water

D zinc oxide

7 The equation shows the reaction between magnesium and sulfuric acid.

$$Mg + H_2SO_4 \rightarrow MgSO_4 + H_2$$

(Mg = 24, H = 1, S = 32, O = 16)

In this reaction, what mass of magnesium sulfate will be formed when 6 g of magnesium reacts with excess sulfuric acid?

A 8 **B** 24 **C** 30 **D** 60

https://xtremepape.rs/

8

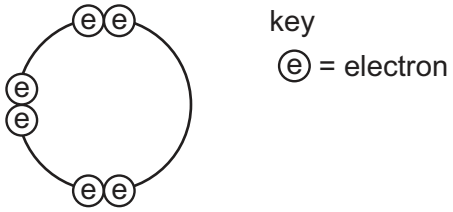

Element X has six electrons in its outer shell.

How could the element react?

A by gaining two electrons to form a positive ion

B by losing six electrons to form a negative ion

C by sharing two electrons with two electrons from another element to form two covalent bonds

D by sharing two electrons with two electrons from another element to form four covalent bonds

9

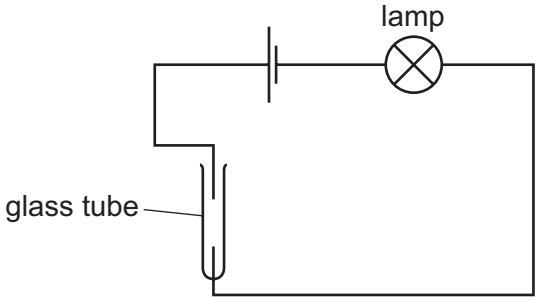

The diagram shows an incomplete circuit.

Which substance causes the lamp to light when added to the glass tube?

A aqueous sodium chloride

B aqueous sugar

C solid sodium chloride

D solid sugar

10 What is the balanced chemical equation for the reaction between calcium and water?

A $Ca + H_2O \rightarrow CaOH + H_2$

B $Ca + H_2O \rightarrow Ca(OH)_2 + H_2$

C $Ca + 2H_2O \rightarrow CaOH + H_2$

D $Ca + 2H_2O \rightarrow Ca(OH)_2 + H_2$

https://xtremepape.rs/

11

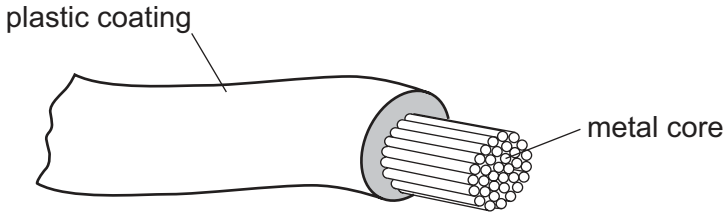

The diagram shows an electrical cable.

Which statement about the substances used is correct?

A The coating is plastic because it conducts electricity well.

B The core is copper because it conducts electricity well.

C The core is copper because it is cheap and strong.

D The core is iron because it is cheap and strong.

12 Statement 1 Hydrogen is used as a fuel.

Statement 2 When hydrogen burns in the air to form water, heat energy is produced.

Which is correct?

A Both statements are correct and statement 2 explains statement 1.

B Both statements are correct but statement 2 does not explain statement 1.

C Statement 1 is correct but statement 2 is incorrect.

D Statement 2 is correct but statement 1 is incorrect.

13 Which substance does **not** require oxygen in order to produce energy?

A coal

B hydrogen

C natural gas

D ^{235}U

14 In which equation is the underlined substance acting as a reducing agent?

A $3\underline{CO} + Fe_2O_3 \rightarrow 2Fe + 3CO_2$

B $\underline{CO_2} + C \rightarrow 2CO$

C $\underline{CuO} + H_2 \rightarrow Cu + H_2O$

D $\underline{CaO} + H_2O \rightarrow Ca(OH)_2$

https://xtremepape.rs/

15

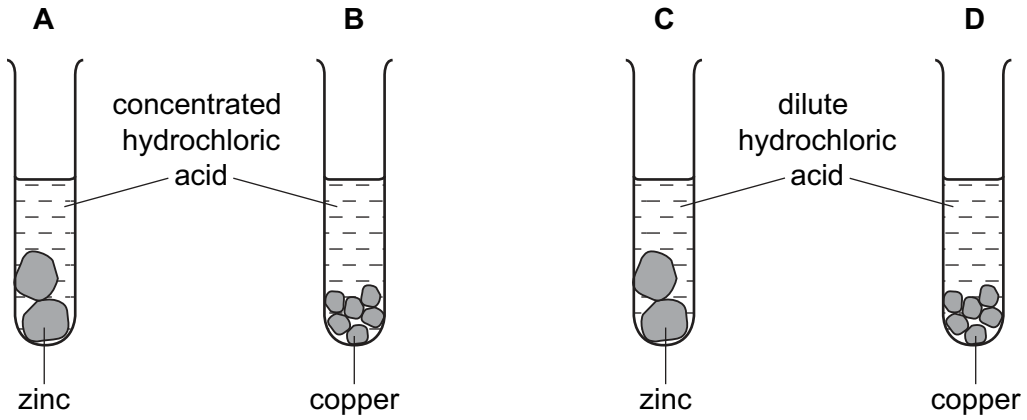

The diagram shows an experiment to compare the rate of reaction when a metal is added to hydrochloric acid.

In which test-tube is the reaction fastest?

16 Two oxides, X and Y, are added separately to dilute sulfuric acid and dilute sodium hydroxide.

X reacts with dilute sulfuric acid but Y does not react.

Y reacts with aqueous sodium hydroxide but X does not react.

Which type of oxide are X and Y?

	acidic oxide	basic oxide	metallic oxide
A	X	Y	X
B	X	Y	Y
C	Y	X	X
D	Y	X	Y

17 Heating pink cobalt(II) chloride crystals forms a blue solid and steam.

The blue solid turns pink when water is added.

Which terms describe the pink cobalt(II) chloride and the reaction?

	pink cobalt(II) chloride is	the reaction is reversible
A	anhydrous	yes
B	anhydrous	no
C	hydrated	yes
D	hydrated	no

https://xtremepape.rs/

18

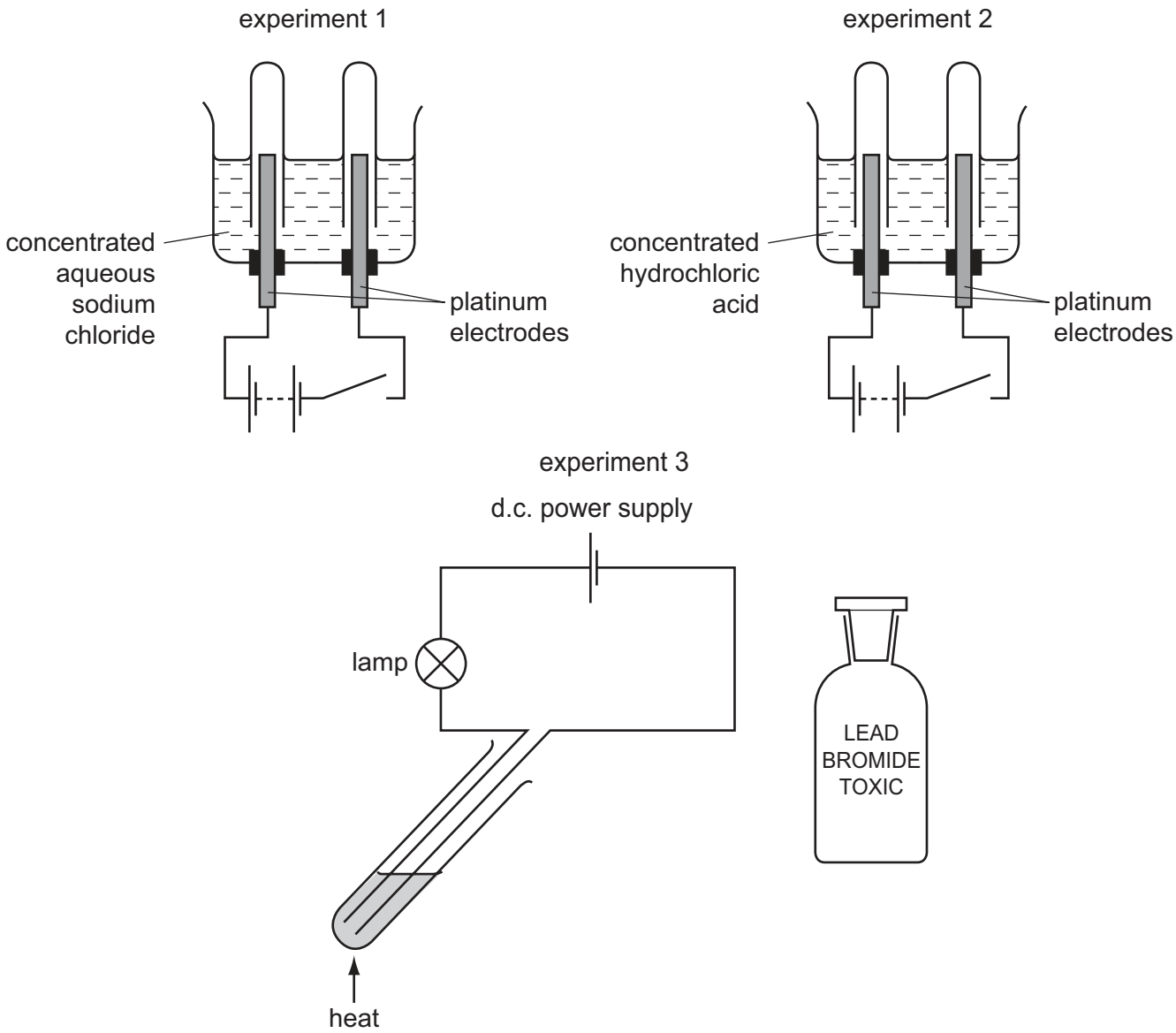

Concentrated aqueous sodium chloride, concentrated hydrochloric acid and molten lead bromide were separately electrolysed in experiments 1, 2 and 3.

Which statement about the electrode products is correct?

A Gases were given off at the anode in experiments 2 and 3 only.

B Gases were given off at the cathode in experiments 1 and 2 only.

C Metals were formed at the anode in experiments 1 and 3 only.

D Metals were formed at the cathode in experiments 1 and 3 only.

19 Which statement about the reaction of acids is correct?

A They react with ammonium salts to form a salt and ammonia only.

B They react with metal carbonates to give a salt and carbon dioxide only.

C They react with metal hydroxides to give a salt and water only.

D They react with metals to give a salt, hydrogen and water only.

https://xtremepape.rs/

20

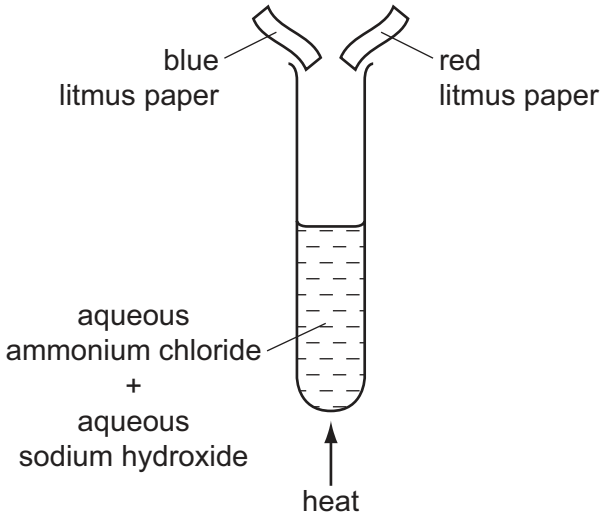

The diagram shows an experiment.

What happens to the pieces of litmus paper?

	blue litmus paper	red litmus paper
A	changes colour	changes colour
B	changes colour	no colour change
C	no colour change	changes colour
D	no colour change	no colour change

21 Two indicators, bromophenol blue and Congo red, show the following colours in acidic solutions and in alkaline solutions.

indicator	acid	alkali
bromophenol blue	yellow	blue
Congo red	violet	red

A few drops of each indicator are added to separate samples of a solution of pH 2.

What are the colours of the indicators in this solution?

	in a solution of pH 2	
	bromophenol blue is	Congo red is
A	blue	red
B	blue	violet
C	yellow	red
D	yellow	violet

https://xtremepape.rs/

22 W, X, Y and Z are elements in the same period in the Periodic Table.

W and Y are metals. X and Z are non-metals.

Which shows the correct order of these elements across the period?

A	W		X		Y		Z	
B	X	Z				W		Y
C	Y					W	X	Z
D	W		Y				X	Z

23 Platinum is a transition metal.

Which statement about platinum is correct?

A It does not catalyse reactions.

B It forms coloured compounds.

C It has a low density.

D It has a low melting point.

24 Which element will be less reactive than the other members of its group in the Periodic Table?

A astatine

B caesium

C fluorine

D rubidium

25 Bromine is in Group VII on the Periodic Table.

Which describes the appearance of bromine at room temperature?

A grey solid

B purple fumes

C red-brown liquid

D yellow gas

https://xtremepape.rs/

26 A substance, X, has the following properties.

1 It has a high melting point.

2 It conducts electricity in the solid and liquid states.

3 It is malleable.

4 It had a high density.

What is X?

A a ceramic

B copper

C graphite

D sodium chloride

27 Why is aluminium used to make food containers?

A It has a low density.

B It is strong.

C It keeps the food hot.

D It resists corrosion.

28 Which statement is incorrect?

A Carbon dioxide is a waste product in the extraction of iron.

B Carbon monoxide is a reducing agent.

C The extraction of iron from hematite involves reduction.

D When iron is converted into steel, oxygen is used to oxidise the iron.

29

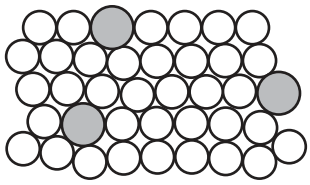

The diagram represents the structure of substance S.

What is S?

A an alloy

B an ionic solid

C a macromolecule

D a pure metal

https://xtremepape.rs/

30 Q, R, S and T are four metals.

Q is found naturally as the metal.

R reacts with steam but not with cold water.

S reacts violently with cold water.

The oxide of T is reduced to T by heating with carbon.

What is the order of reactivity of the four metals, starting with the most reactive first?

A Q → R → T → S

B Q → T → R → S

C S → R → Q → T

D S → R → T → Q

31

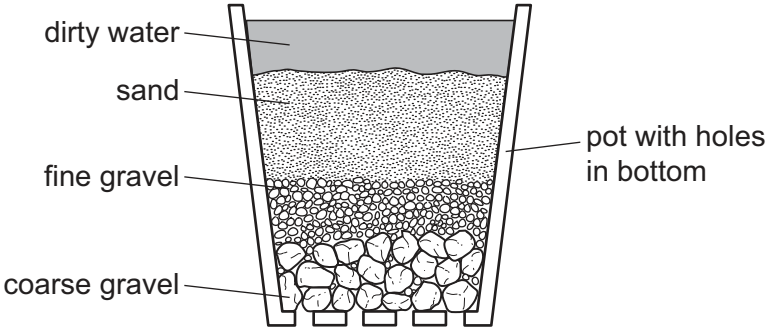

The diagram shows a stage in the purification of dirty water.

Which process does this apparatus show?

A chlorination

B condensation

C distillation

D filtration

https://xtremepape.rs/

32

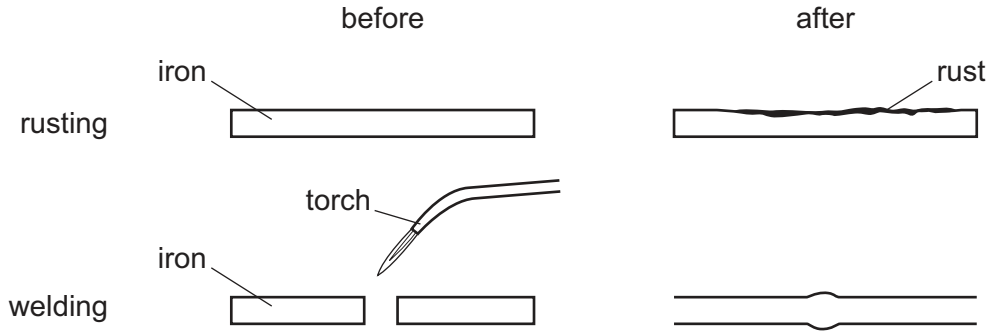

The diagrams show two processes.

For which processes is oxygen involved?

	rusting	welding
A	✓	✓
B	✓	✗
C	✗	✓
D	✗	✗

33 Which substance would make the best general fertiliser?

	relative amount			solubility in water
	P	K	N	
A	5	0	5	soluble
B	5	5	20	insoluble
C	5	10	15	soluble
D	10	5	10	insoluble

34 Which information about carbon dioxide and methane is correct?

		carbon dioxide	methane
A	formed when vegetation decomposes	✓	✗
B	greenhouse gas	✓	✓
C	present in unpolluted air	✗	✗
D	produced during respiration	✗	✓

key
✓ = true
✗ = false

https://xtremepape.rs/

35 Which process does **not** produce carbon dioxide?

A fermentation

B respiration

C the production of lime from limestone

D the treatment of acidic soil with lime

36 Organic compounds may have names ending in -ane, -ene, -ol or -oic acid.

How many of these endings indicate the compounds contain double bonds in their molecules?

A 1 **B** 2 **C** 3 **D** 4

37

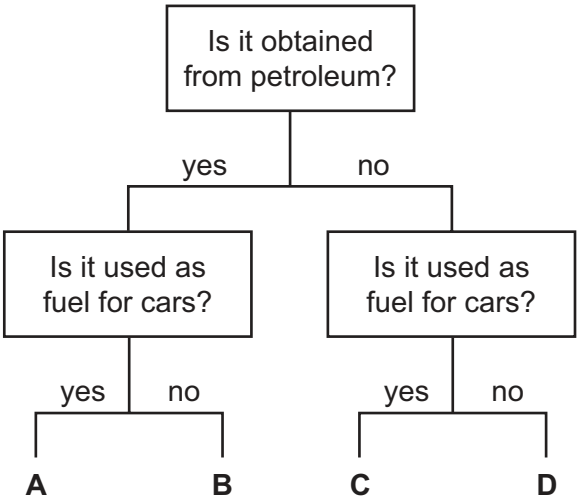

In the flow chart, which fuel could be gasoline?

38

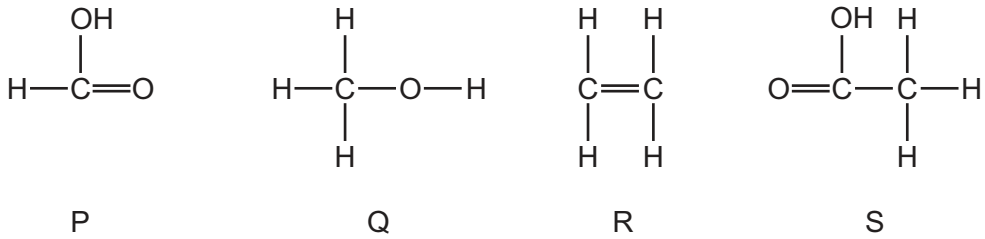

The structures of four molecules are shown.

Which two molecules belong to the same homologous series?

A P and Q **B** P and S **C** Q and R **D** R and S

https://xtremepape.rs/

39 Which columns describe the hydrocarbons ethane and ethene?

	1	2	3	4
state at room temperature	gas	gas	liquid	liquid
reaction with oxygen	burns	burns	burns	burns
reaction with aqueous bromine	no reaction	decolourises bromine	no reaction	decolourises bromine

A 1 (ethane) and 2 (ethene)

B 1 (ethane) and 4 (ethene)

C 2 (ethene) and 3 (ethane)

D 3 (ethane) and 4 (ethene)

40 Which process is **not** used during the production of ethanol?

A addition of steam to ethene

B fermentation

C fractional distillation

D reacting ethane with oxygen

© UCLES 2013

https://xtremepape.rs/

DATA SHEET
The Periodic Table of the Elements

Group I	Group II											Group III	Group IV	Group V	Group VI	Group VII	Group 0
							1 **H** Hydrogen 1										4 **He** Helium 2
7 **Li** Lithium 3	9 **Be** Beryllium 4											11 **B** Boron 5	12 **C** Carbon 6	14 **N** Nitrogen 7	16 **O** Oxygen 8	19 **F** Fluorine 9	20 **Ne** Neon 10
23 **Na** Sodium 11	24 **Mg** Magnesium 12											27 **Al** Aluminium 13	28 **Si** Silicon 14	31 **P** Phosphorus 15	32 **S** Sulfur 16	35.5 **Cl** Chlorine 17	40 **Ar** Argon 18
39 **K** Potassium 19	40 **Ca** Calcium 20	45 **Sc** Scandium 21	48 **Ti** Titanium 22	51 **V** Vanadium 23	52 **Cr** Chromium 24	55 **Mn** Manganese 25	56 **Fe** Iron 26	59 **Co** Cobalt 27	59 **Ni** Nickel 28	64 **Cu** Copper 29	65 **Zn** Zinc 30	70 **Ga** Gallium 31	73 **Ge** Germanium 32	75 **As** Arsenic 33	79 **Se** Selenium 34	80 **Br** Bromine 35	84 **Kr** Krypton 36
85 **Rb** Rubidium 37	88 **Sr** Strontium 38	89 **Y** Yttrium 39	91 **Zr** Zirconium 40	93 **Nb** Niobium 41	96 **Mo** Molybdenum 42	**Tc** Technetium 43	101 **Ru** Ruthenium 44	103 **Rh** Rhodium 45	106 **Pd** Palladium 46	108 **Ag** Silver 47	112 **Cd** Cadmium 48	115 **In** Indium 49	119 **Sn** Tin 50	122 **Sb** Antimony 51	128 **Te** Tellurium 52	127 **I** Iodine 53	131 **Xe** Xenon 54
133 **Cs** Caesium 55	137 **Ba** Barium 56	139 **La** Lanthanum 57 *	178 **Hf** Hafnium 72	181 **Ta** Tantalum 73	184 **W** Tungsten 74	186 **Re** Rhenium 75	190 **Os** Osmium 76	192 **Ir** Iridium 77	195 **Pt** Platinum 78	197 **Au** Gold 79	201 **Hg** Mercury 80	204 **Tl** Thallium 81	207 **Pb** Lead 82	209 **Bi** Bismuth 83	**Po** Polonium 84	**At** Astatine 85	**Rn** Radon 86
Fr Francium 87	226 **Ra** Radium 88	227 **Ac** Actinium 89 †															

140 **Ce** Cerium 58	141 **Pr** Praseodymium 59	144 **Nd** Neodymium 60	**Pm** Promethium 61	150 **Sm** Samarium 62	152 **Eu** Europium 63	157 **Gd** Gadolinium 64	159 **Tb** Terbium 65	162 **Dy** Dysprosium 66	165 **Ho** Holmium 67	167 **Er** Erbium 68	169 **Tm** Thulium 69	173 **Yb** Ytterbium 70	175 **Lu** Lutetium 71
232 **Th** Thorium 90	**Pa** Protactinium 91	238 **U** Uranium 92	**Np** Neptunium 93	**Pu** Plutonium 94	**Am** Americium 95	**Cm** Curium 96	**Bk** Berkelium 97	**Cf** Californium 98	**Es** Einsteinium 99	**Fm** Fermium 100	**Md** Mendelevium 101	**No** Nobelium 102	**Lr** Lawrencium 103

*58-71 Lanthanoid series
†90-103 Actinoid series

Key

a
X
b

a = relative atomic mass
X = atomic symbol
b = proton (atomic) number

The volume of one mole of any gas is 24 dm^3 at room temperature and pressure (r.t.p.).

Permission to reproduce items where third-party owned material protected by copyright is included has been sought and cleared where possible. Every reasonable effort has been made by the publisher (UCLES) to trace copyright holders, but if any items requiring clearance have unwittingly been included, the publisher will be pleased to make amends at the earliest possible opportunity.

University of Cambridge International Examinations is part of the Cambridge Assessment Group. Cambridge Assessment is the brand name of University of Cambridge Local Examinations Syndicate (UCLES), which is itself a department of the University of Cambridge.

© UCLES 2013

https://xtremepape.rs/